HAL
open science

MATHEMATICAL MORPHOLOGY EXERCISES With MAMBA (Release 1)

Serge Beucher

To cite this version:

Serge Beucher. MATHEMATICAL MORPHOLOGY EXERCISES With MAMBA (Release 1). Master. Segmentation morphologique, Saint-Etienne, France. 2014, pp.41. cel-01134646

HAL Id: cel-01134646

https://hal.science/cel-01134646

Submitted on 24 Mar 2015

HAL is a multi-disciplinary open access archive for the deposit and dissemination of scientific research documents, whether they are published or not. The documents may come from teaching and research institutions in France or abroad, or from public or private research centers.

L'archive ouverte pluridisciplinaire **HAL**, est destinée au dépôt et à la diffusion de documents scientifiques de niveau recherche, publiés ou non, émanant des établissements d'enseignement et de recherche français ou étrangers, des laboratoires publics ou privés.

© 2014, Serge Beucher

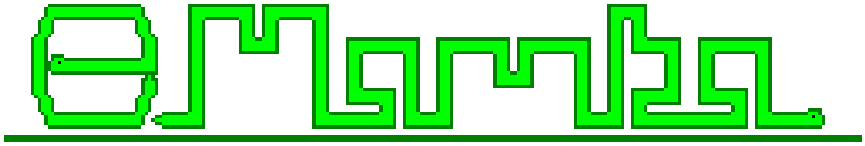

MATHEMATICAL MORPHOLOGY EXERCISES With MAMBA

(Release 1)

Serge BEUCHER

Copyright © 2014 Serge Beucher, All Rights Reserved.

© 2014, Serge Beucher

TABLE OF CONTENTS

Introduction **3**

Basic notions **4**
Notations 4
Definitions 4
Some relations 6
Other definitions 6
Exercises 7

Erosions & dilations **9**
Erosions, dilations, reminder 9
Exercises 10

Measures **13**
Reminder 13
Measures and morphological transformations 13
Exercises 13

Openings, closings **16**
Openings, closings, definitions 16
Exercises 16

Morphological filters **20**
Reminder 20
Contrasts, reminder 20
Exercises 21

Geodesy **23**
Reminder, binary case 23
Greytone case 23
Exercises 24

Residues 1 **28**
Gradients 28
Top-hat 29
Exercises 29

Residues II, Thinnings and thickenings **31**
Introduction 31
Binary thinnings, reminder 31
Homotopy 31
Greytone thinnings 32

Exercises 32

Segmentation **36**
Zone of influence 36
Watershed transformation 36
Exercises 37

© 2014, Serge Beucher

INTRODUCTION

This document is the first draft of a Mathematical Morphology (abbreviated MM) exercises book using the MAMBA Image library. It is the adaptation to this library of a former handbook I have written fifteen years ago which came with the Micromorph software. Some exercises have been removed, some new ones have been added, these latter ones being taken from the examples described in the MAMBA user manual.

Compared to the Micromorph release, the philosophy of these new exercises is somewhat different as the reader is not encouraged to design the various morphological operators contained in the library. This task would certainly be too boring and not really very useful to understand how these operators work and what is their purpose. Therefore, we simply give some hints and suggestions regarding the choice, among all the available operators, of those which could be relevant to solve the proposed problems.

Another important difference lies in the fact that, for the time being, no solution to the exercises is provided. This solution handbook will hopefully be released in the near future.

The reader is invited to get and to read the various documentation coming with the MAMBA library.in order to benefit from these exercises.

No doubt that many flaws and errors still appear in this document. My apologies for this.

I would like also to thank Nicolas Beucher for his major involvement in the design of the MAMBA software, the writing of the documentation, the examples, the MAMBA web page, etc.

Fontainebleau, February 2, 2014

© 2014, Serge Beucher

Chapter 1

BASIC NOTIONS

In this chapter are reviewed the various notations used throughout this book, together with some elementary definitions and operators. To know how to use MAMBA software, have a look to the following manuals:
- The MAMBA Image Library User manual
- The MAMBA Image Library Python Reference
- The MAMBA Image Library Python Quick Reference.

All these manuals are available at the MAMBA web site (http://www.mamba-image.org).

1.1. Notations

Sets represent binary images, functions (from $\mathbb{R}^2$ into $\mathbb{R}$) represent greytone images.

1.1.1. Sets

Sets are generally denoted with capital letters, X, Y, Z. X_i is the i-th connected component of the set X.

1.1.2. Structuring elements

The capital letters B, H, L, M, T, etc... are used for the structuring elements. T_1 , T_2 are the two components of a two-phase structuring element $T = (T_1 ,T_{23})$.

1.1.3. Functions

Functions are generally denoted with small letters, f, g, h, etc. .

1.1.4. Set and function transforms

The greek capital letters Ψ, Φ etc., denote transforms. $\Phi(X)$ ($\Phi(f)$ respectively) is the result of the transformation Φ applied to the set X (to the function f respectively).

1.1.5. Sub-graph

The sub-graph or umbra of a function f from $\mathbb{R}^2$ into $\mathbb{R}$ is denoted by U(f) and represents the set of the points (x,y) of $\mathbb{R}^2 x \mathbb{R}$ such that $y \leq f(x)$.

1.2. Definitions

1.2.1.

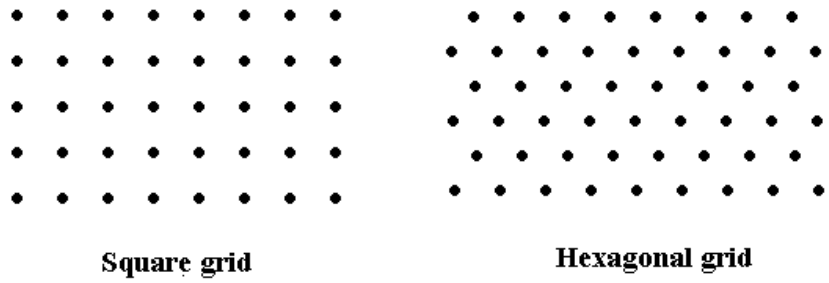

Raster

$\mathbb{N}$ generally denotes the integer set (i.e. positive, negative numbers or zeros), $\mathbb{N}^2$ the set of ordered pairs of two integers. $\mathbb{N}^2$ is called a raster, and its elements are the pixels.

1.2.2.

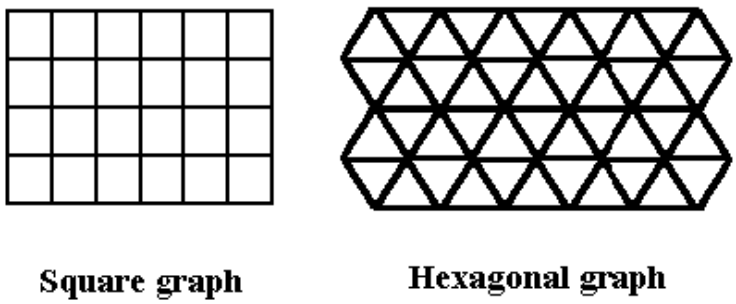

Grid, neighborhood graph

A graph is defined by a set of points which are called the vertices of the graph, and a set of pairs of points taken among the vertices and called the edges of the graph.
A 2-D grid is a graph:
- whose vertices belong to $\mathbb{N}^2$
- which is invariant under translation in $\mathbb{N}^2$
- and where the segments joining every edge extremity cannot cross each other.

Apart from a few exceptions, the exercises deal with the hexagonal grid (this corresponds to the default setup in MAMBA)..

1.2.3. Complementation

1.2.3.1. Binary images

X^c is the complementary set of X. Any point x which is not included in X belongs to X^c.

1.2.3.2. Greytone images

Image complementation is defined by:

$$f^c = MAX - f$$

where f is the original image and MAX is the maximum grey level that can be used according to the MAMBA image depth (256 for 8-bit images, 2^{32} for 32-bit images).

1.2.4. Union, intersection

1.2.4.1. Binary images

$X \cup Y$ represents the union of the two sets X and Y, that is the set of all the points that belongs to X or to Y. $X \cap Y$ represents the intersection of the two sets X and Y, that is the set of all the points that both belong to X and Y.

1.2.4.2. Greytone images, Sup, inf

Sup(f,g), also denoted f∨g, designates the sup of two functions f and g: for every point x, (f∨g)(x) is the higher of the two values f(x) and g(x). Inf(f,g), also denoted f∧g, designates the inf of two functions f and g: for every point x, (f∧g)(x) is the smaller of the two values f(x) and g(x).

1.3. Some relations

1.3.1. De Morgan's formulae

These formulae express the duality of union and intersection:

$$(X \cup Y)^c = X^c \cap Y^c \text{ and } (X \cap Y)^c = X^c \cup Y^c$$

Similarly:

$$(f \vee g)^c = f^c \wedge g^c \text{ and } (f \wedge g)^c = f^c \vee g^c$$

1.3.2. Difference, symmetrical difference

X\Y denotes the set difference of X and Y. It is the set of those points belonging to X and not to Y.

$$X \backslash Y = X \cap Y^c$$

X*Y denotes the symmetrical set difference. It is the set of the points that belong to one and only one of the two sets X and Y.

$$X*Y = (X \cap Y^c) \cup (Y \cap X^c) = (X \cup Y) \backslash (X \cap Y)$$

1.3.3 Commutativity, associativity, distributivity

Union, symmetrical difference and intersection are commutative and associative operations. The same properties apply to sup and inf.

commutativity: $X \cup Y = Y \cup X$

$f \vee g = g \vee f$

associativity : $(X \cup Y) \cup Z = X \cup (Y \cup Z) = X \cup Y \cup Z$

$(f \vee g) \vee h = f \vee (g \vee h)$

Union and intersection are mutually distributive:

$$(X \cup Y) \cap Z = (X \cap Z) \cup (Y \cap Z)$$
$$(X \cap Y) \cup Z = (X \cup Z) \cap (Y \cup Z)$$

and so are sup and inf:

$$(f \vee g) \wedge h = (f \wedge h) \vee (g \wedge h)$$
$$(f \wedge g) \vee h = (f \vee h) \wedge (g \vee h)$$

1.4. Other definitions

You will find below a quick reminder of some definitions which will be useful all along the exercises.

1.4.1. Increasing transformations

A transformation Ψ is said to be increasing if it satisfies:

$$X \subset Y \Rightarrow \Psi(X) \subset \Psi(Y)$$
$$f \leq g \Rightarrow \Psi(f) \subset \Psi(g)$$

1.4.2. Extensivity

Ψ is extensive if:

$$X \subset \Psi(X) \text{ or } f \leq \Psi(f)$$

1.4.3. Idempotence

Ψ is idempotent if:

$$\Psi[\Psi(X)] = \Psi(X) \text{ or } \Psi[\Psi(f)] = \Psi(f)$$

1.4.4. Duality by complementation

Φ and $\Psi$are both dual transformations if:

$$\Phi(X) = [\Psi(X^c)]^c \text{ or } \Phi(f) = [\Psi(f)^c]^c$$

EXERCISES

Exercise n° 1

This exercise aims at getting familiar with the MAMBA library. Perform the following operations:

- Load images into memory (use the various ways available in MAMBA to do this).
- Display images, change the display palettes, use the superposer, etc.
- Save images.
- Get image information (size, depth, etc.).
- Use the interactive thresholder tool.

To achieve this, use the following MAMBA operators: **load**, **showDisplay**, **hideDisplay**, **save**, **setPalette**, **Superpose**. Use also the **imageMb** constructor and its corresponding methods: **getSize**, **getDepth**.

For this exercise and for the following, you can use the images which are provided in the ***Images_Mamba*** directory. Five sub-directories are available: ***bin*** contains binary images, ***grey*** contains greyscale images (8-bit), ***color*** (self explanatory), ***32bit*** contains 32-bit images and ***3D*** contains few 3D images. Once copied on your disk, you are adviced to define the Python working directory as such:

```
import os
os.chdir("c:/Images_Mamba")
```

to avoid long and boring path entries while manipulating these images.

Exercise n° 2

Prove that the function operators inf and sup can be expressed as set operations on sub-graphs. (Prove in particular that the intersection of the sub-graphs f and g is the sub-graph of the inf of f and of g).

Verify this with MAMBA (take two grey scale images and use the **threshold** and logic operators).

Exercise n° 3

1) Prove and verify the De Morgan's formulae.

2) A transformation Ψ is defined as follows:

$$\Psi(X) = X \cup Y \text{ , Y fixed set}$$

- Is this transformation increasing, extensive, idempotent?
- Does there exist a dual transformation, and if so, indicate it.

3) Practice the corresponding MAMBA operators (**logic**, **diff**).

Exercise n° 4

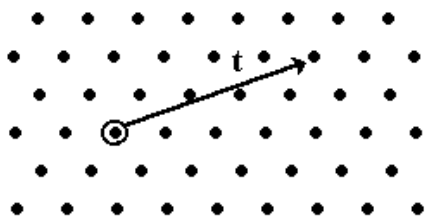

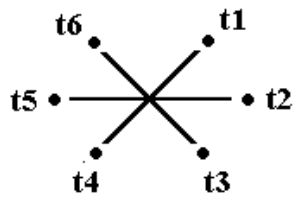

On the hexagonal grid each point has six neighbors. Translations are easily defined on this grid.

Each translation is composed of elementary ones, e.g.:

$$t = t_1 \circ t_1 \circ t_2 \circ t_2 \circ t_2$$

The set of translations equipped with the composition law constitutes the group of displacements.

Practice the different shift operators available in MAMBA (**shift**, **shiftVector**). Do these operators satisfy this group structure? Verify and explain your answer. (This phenomenon is the first occurrence of the edge effects resulting from the fact that we work on a finite field of analysis).

As a reminder, edge effects are due to the fact that, by default, MAMBA assumes that pixels liable to fall outside the field are lost. When re-entering these pixels (by means of a translation in another direction), they are given an arbitrary value. This behavior will have important consequences for the definition of geodesic transforms, but also for classical euclidean transforms. This will clearly appear in the following exercises.

© 2014, Serge Beucher

Chapter 2

EROSIONS & DILATIONS

2.1. Erosions, dilations, reminder

2.1.1. Binary case

The dilation of a set X by a set B of center O called a structuring element is a set Y thus defined:

$$Y = X \oplus \check{B} = \{x \ : B_x \cap X = \emptyset \ \}$$

where $B_x = \left\{x + \overrightarrow{Ob}, b \in B\right\}$.

$(X \oplus \check{B})$ can also be written:

$$X \oplus \check{B} = \bigcup_{b \in \check{B}} X_{\overrightarrow{Ob}}$$

$\check{B}$ is the transposed set of B (i. e. the symmetrical set of B with respect to O). The dilated set Y is then the union of the translates of X.

Similarly, the eroded set is defined by:

$$Z = X \ominus \check{B} = \{x \ : B_x \subset X\}$$

which is also written:

$$X \ominus \check{B} = \bigcap_{b \in \check{B}} X_{\overrightarrow{Ob}}$$

These two transformations have the following properties:

$$\begin{aligned} (X \cup Y) \oplus \check{B} &= (X \oplus \check{B}) \cup (Y \oplus \check{B}) \\ (X \cap Y) \ominus \check{B} &= (X \ominus \check{B}) \cap (Y \ominus \check{B}) \\ (X \oplus \check{B}_1) \oplus \check{B}_2 &= X \oplus (\check{B}_1 \oplus \check{B}_2) \\ (X \ominus \check{B}_1) \ominus \check{B}_2 &= X \ominus (\check{B}_1 \oplus \check{B}_2) \end{aligned} \tag{1}$$

which hold, whichever are the centers of B, B_1 et B_2 .

2.1.2. Greytone case

The sub-graph U(f) of a function f can be eroded and dilated by a three-dimensional structuring element B and it can be shown, under certain conditions, that the dilation (resp. the erosion) of a sub-graph is still the sub-graph of a function, called the dilation (resp. the erosion) of f by B and denoted $f \oplus \check{B}$ (resp. $f \ominus \check{B}$).

If the structuring elements are planar, the dilation of a function f can be written:

$$(f \oplus \check{B})(x) = \sup_{b \in \check{B}} \left(f\left(x + \overrightarrow{Ob} \right) \right)$$

or else:

$$f \oplus \check{B} = \sup_{b \in \check{B}} f_{\overrightarrow{Ob}}$$

where $f_{\overrightarrow{Ob}}$ is the translated function of f of vector $\overrightarrow{Ob}$.

Similarly, the erosion is defined by:

$$(f \ominus \check{B})(x) = \inf_{b \in \check{B}} \left(f\left(x + \overrightarrow{Ob} \right) \right)$$

or else:

$$f \ominus \check{B} = \inf_{b \in \check{B}} f_{\overrightarrow{Ob}}$$

The relations (1) are immediately transposable to functions.

$$(f \vee g) \oplus B = (f \oplus B) \vee (g \oplus B) \qquad (1')$$
$$(f \wedge g) \ominus B = (f \ominus B) \wedge (g \ominus B)$$
$$(f \oplus B_1) \oplus B_2 = f \oplus (B_1 \oplus B_2)$$
$$(f \ominus B_1) \ominus B_2 = f \ominus (B_1 \oplus B_2)$$

EXERCISES

Exercise n° 1

1) Prove relations (1) and (1').
2) Prove or invalidate the following statements:
- Erosion and dilation are increasing,
- extensive, anti-extensive,
- idempotent,
- dual.

Exercise n° 2

1) Use the MAMBA operators (**linearErode**, **linearDilate**, **doublePointErode**, **doublePointDilate**) to perform the following transformations:
- erosion and dilation by a segment of size n (consisting of n+1 consecutive points) in both binary and greytone cases.

$$X \ominus \check{L}_n,\ X \oplus \check{L}_n,\ f \ominus \check{L}_n,\ f \oplus \check{L}_n$$

- erosion and dilation by a pair of points at a distance n:

$$X \ominus \check{K}_n,\ X \oplus \check{K}_n,\ f \ominus \check{K}_n,\ f \oplus \check{K}_n$$

(the origin of the two structuring elements is arbitrarily chosen at one extremity)
2) Prove that:

$$X \ominus \check{L}_n \subset X \ominus \check{K}_n$$

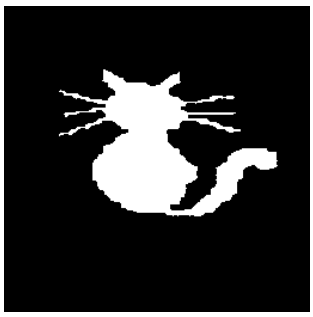
cat

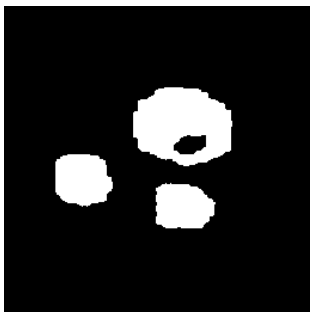
objects

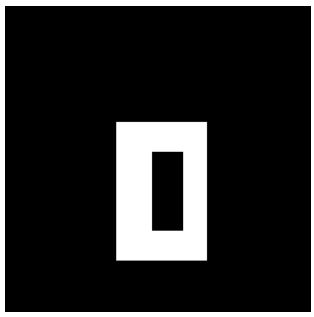
shape

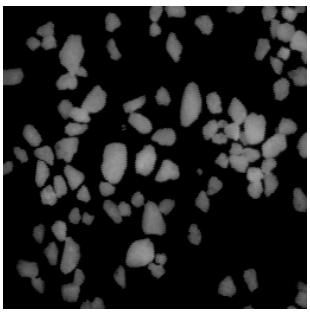
salt

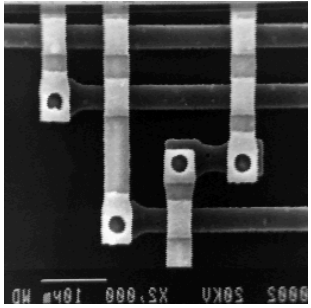
circuit

Exercise n° 3

1) Prove that an elementary hexagon may be generated by three successive dilations of a point by three judiciously chosen segments. Then, deduce an algorithm that allows to obtain the erosion and the dilation by an hexagon. Program these transformations (both for the hexagonal and square grids), and verify your algorithms on binary and greytone images.
2) Verify the duality of these transformations. Is the result satisfactory?
In the hexagonal case, the erosion and the dilation are not correct when the transformations are made using only three directions. Therefore, it is necessary, in order to obtain unbiased transformations at the edges, to perform the hexagonal erosion and dilation by means of translations in the six main directions of the grid.

Exercise n° 4

1) Perform erosions and dilations on binary and greyscale images (use the **erode** and **dilate** operators).
2) Which structuring element is used?
3) Modify the structuring element. Use a square one.
4) Can you explain the behavior of these operators at the edge of the images? Change the edge parameter and see what happens.

You will see, in this exercise, that binary or greytone erosions produce a dark border when you change the edge parameter to **EMPTY**. In this mode, the outside of the image is considered as being empty. The objects under study are entirely included in the field of analysis. However, this mode is penalizing, especially for greytone images because it deeply reduces the image field when the size of the transformation increases. Therefore, when setting the edge to **FILLED**, the structuring element B when crossing the boundary of the image field D does not take into account its points which are outside D. This is equivalent to perform the transformation with the structuring element $B \cap D$.

Exercise n° 5

1)

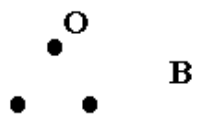

Program the erosion by an elementary triangle, pointing upwards (take the point for origin).

2) Program also the erosion by a 2x2 square.
3) What happens when the transformation is iterated? (Perform $(X \ominus \check{B}) \ominus \check{B}$). Represent the structuring element B' such that:

$$(X \ominus \check{B}) \ominus \check{B} = X \ominus \check{B}'$$

A simple way to know how it looks is to dilate a point by B, twice. Indeed:

$$\left[\{.\} \oplus \check{B}\right] \oplus \check{B} = \check{B} \oplus \check{B} = \overline{\check{B} \oplus \check{B}}$$

$$(X \ominus \check{B}) \ominus \check{B} = X \ominus (\check{B} \oplus \check{B}) \Rightarrow B' = B \oplus B$$

4) Program the dilation by a triangle pointing downwards.
5)

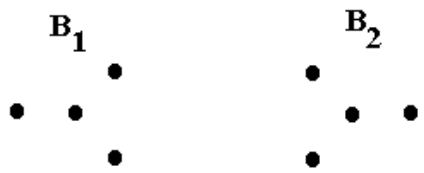

Perform the dilations by the following structuring elements:

If H is the elementary hexagon, find the structuring element which is equivalent to:

$$B_1 \oplus H \oplus B_2$$

In this exercise, the class **structuringElement** will be useful to define some of the proposed structuring elements. Note also that some of them already exist in MAMBA: **TRIANGLE**, **SQUARE2x2**, **TRIPOD**, etc.

Exercise n° 6

1) Use the dilations and erosions by dodecagons and octogons (**dodecagonalErode**, **dodecagonalDilate**, **octogonalErode**, **octogonalDilate**). Can you explain how these operations are performed (see previous exercise)?

2) Use large structuring elements (size > 100) and compare the speed of the previous operators with the speed of the **largeDodecagonalDilate** and **largeOctogonalDilate** transforms. Which kind of difficulty must be overcome when programming these large structuring elements?

Exercise n° 7: Distance function

Let d be a distance defined on the points of the euclidean grid (length of the shortest path drawn on the grid between two points). At any point x of X, the value of the distance function is $dist(x) = d(x, X^c) = \min_{y \in X^c} d(x, y)$.

Prove that if d is the distance defined on the hexagonal grid as the length of the shortest path drawn on the grid between two points, the distance function can be obtained by means of the successive erosions of X by a hexagon.

To do this,use the **computeDistance** operator and compare successive thresholds of the obtained distance function with the corresponding erosions of increasing sizes.

© 2014, Serge Beucher

Chapter 3

MEASURES

3.1. Reminder

Any morphological transformation is to lead eventually to a measure on the transformed set. The main function of a transformation (or sequence of transformations) is to detect the objects to be measured: the openings revealing size distributions are an example.
Measures that satisfy good compatibility properties with translations and homothetics are not so numerous. Namely:
- area
- diameter variations
- perimeter
- connectivity number

3.2. Measures and morphological transformations

Any measurement consists of two steps: transformation + counting of the points of the transformed image. Measuring an area is very simple as the transformation is identity, it then amounts to counting the points of the set. Besides, this measure is obtained when applying the **computeVolume** MAMBA operator on any binary image.
In digitized images, the intercept numbers correspond to diameter variations:

$$I_1 = N(0\ 1)\ ;\ I_2 = N\begin{pmatrix} & 1 \\ 0 & \end{pmatrix}\ ;\ I_3 = N\begin{pmatrix} 1 & \\ & 0 \end{pmatrix}$$

The transformation associated with this measure then consists in extracting the intercepts.
Measuring the connectivity number is a little more complex, since it requires double transformations and counting:

$$v = N\begin{pmatrix} 0 & & 0 \\ & 1 & \end{pmatrix} - N\begin{pmatrix} & 0 & \\ 1 & & 1 \end{pmatrix}$$

Remind that in the plane, the connectivity number is considered as the number of connected components minus the number of holes.
Programming measures is not enough, you have to learn how to interpret the results. Some of the following exercises are intended to familiarize you with this important step of morphological treatments.

EXERCISES

Exercise n° 1
The area of a binary image can be obtained with the **computeVolume** operator which also provides the volume of a greytone image (8-bit and 32-bit).
1) Program the measurement of the intercept numbers (diameters) in the various directions of the hexagonal grid.

2) Program the measurement of the connectivity number. Test your algorithms on the *holes* and *cells* images.
3) Program the measurement of the perimeter. Indicate several ways of obtaining this measure and compare their respective accuracy.

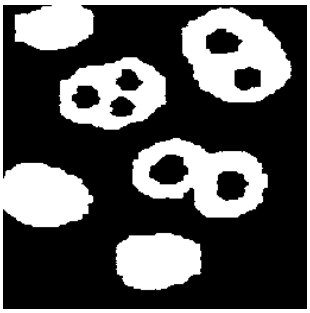
holes

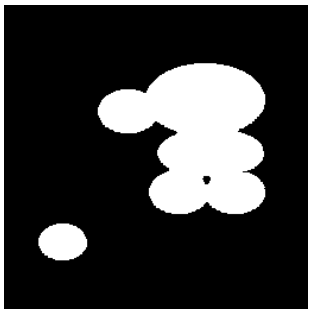
cells

Exercise n° 2: transitive and stationary hypotheses
Observing the *grains1* image suggests that the set under study is entirely known and included in the field of measurement. In that case, it is quite legitimate to speak of the area of the set and of its connectivity number. Similarly, it is possible to define the area of the eroded (or dilated) set provided that it is entirely contained in the field of measurement. Under this assumption of exhaustive knowledge, the working mode is said to be transitive.
Conversely, on the *grains2* image, such a hypothesis is hardly acceptable. Obviously, only a part of a more extended set appears in the field of analysis. In that case, the only meaningful measures are those related to the unit area: ratio, specific connectivity number, etc. . We then speak of a stationary working mode. Measurements are performed by constructing non biased estimates. Thus, the ratio of a set X is estimated by:

$$t = \frac{mes(X \cap D)}{mes(D)}$$

D is the field of measurement, and $X \cap D$ corresponds to the part of set X that is known.
1) Can you compute a non biased estimate of the ratio of the eroded set X? (As the eroded set X is biased in the field D, you have to find a field D' in which the eroded set is exact, and use it to obtain the ratio estimate).
2) Same question for the dilated set.
3) Similarly, give an unbiased estimate of the ratio of the opened and closed sets.

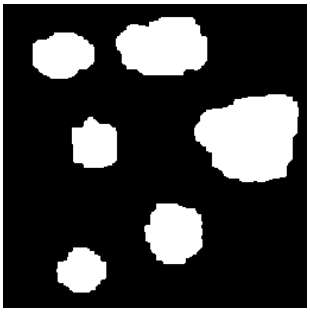
grains1

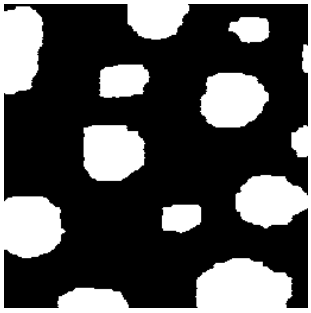
grains2

Exercise n° 3
C(l) denotes the covariance of size l, the measure of the area (transitive case) or of the ratio (stationary case) of the set X eroded by a pair of points at a distance l. In fact the transformation itself is often called covariance.

© 2014, Serge Beucher

In the stationary case, the covariance is an estimate of the probability for a pair of points to be included into the set X assumed to extend to the whole space.
1) Program the covariance. To do so, refer to the suggestions made below. (Especially, as concerns the plotting of the curve).
2) Interpret the main features of the curve C(l), more particularly C(0), C(∞), tangent at the origin, and overall outlook of the curve.
3) Application to *particle1*, *particle2* and *eutectic* images.

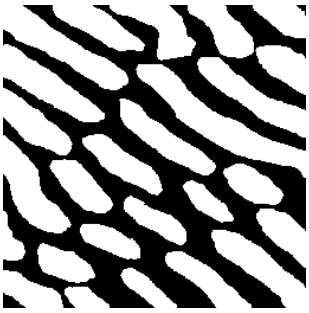
eutectic

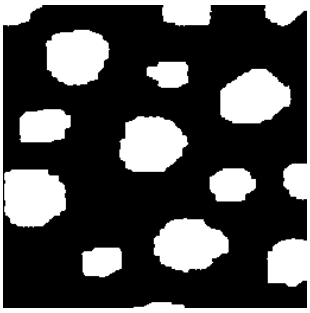
particle1

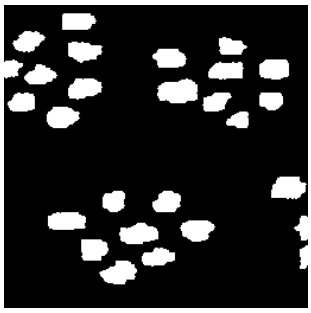
particle2

© 2014, Serge Beucher

Chapter 4

OPENINGS, CLOSINGS

4.1. Openings, closings, definitions

4.1.1. Binary case

Erosion and dilation lead to the definition of two new transformations, the opening γ and the closing φ:

$$\gamma(X) = (X \ominus \check{B}) \oplus B$$
$$\varphi(X) = (X \oplus \check{B}) \ominus B$$

4.1.2. Greytone case

The opening and the closing are defined similarly:

$$\gamma(f) = (f \ominus \check{B}) \oplus B$$
$$\varphi(f) = (f \oplus \check{B}) \ominus B$$

4.1.3. Properties, size distribution

The opening is an increasing and anti-extensive operation. The closing is increasing and extensive. The two transformations are idempotent.

If λB denotes the homothetic set of a convex set B, the opening is a size distribution. In particular:

$$if\ \lambda > \mu,\ [(X)_{\lambda B}]_{\mu B} = \left[(X)_{\mu B}\right]_{\lambda B} = (X)_{\lambda B}$$
$$[(f)_{\lambda B}]_{\mu B} = \left[(f)_{\mu B}\right]_{\lambda B} = (f)_{\lambda B}$$

The opening and the closing are used for size distribution analysis on the one hand, and for filtering on the other hand. These two kinds of use are illustrated in the exercises.

EXERCISES

Exercise n° 1

1) In order to program the following transformations, use the ones (erosions, dilations) already generated in the dictionary:
- opening and closing by a hexagon of size n,
- opening and closing by a segment of size n and
- opening and closing by a pair of points at a distance n.

2) Compare your results with the MAMBA operators (**open**, **close**).

3) Verify the properties stated above. Prove in particular the duality of opening and closing. Verify also that the opening by a pair of points is not a size distribution (openings of small size suppress more points than openings of greater size).

Exercise n° 2

The purpose of this exercise is to get you used to the behavior of opening and closing. So, feel free to use the transformations introduced in the previous exercise and apply them to

the provided images (*grains1*, *grains2*, *particle1*, *particle2*, *balls*, *metal1*, *metal2*, *salt*, *knitting*, *muscle*). To help you in your quest, here are some guidelines.

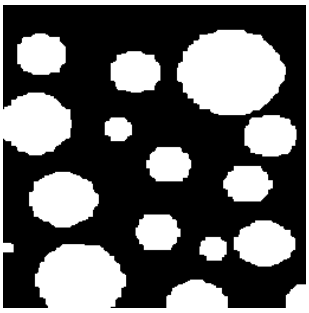
balls

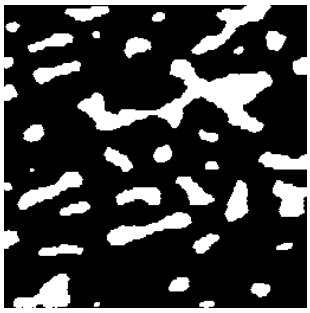
metal1

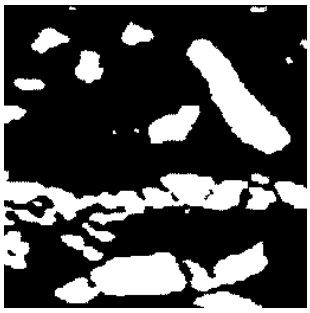
metal2

1) Verify the behavior of the opening as a size distribution, by applying transformations of increasing size to the images *grains2*, *balls*, *salt*, *knitting*, *muscle*.
2) The notion of size distribution (or granulometry) is not related to the notion of particle. Closings allow to perform (by duality) the size distribution of pores, and thus to reveal the spatial distribution of the connected components of a set (images *particle2*, *salt*, *knitting*, *muscle*).
3) Both opening and closing "sieve" the connected components of a set according to their size, but also according to their shape. You can observe this by performing hexagonal openings of increasing size on the image *balls*. Besides, opening "hexagonalizes" the remaining connected components.
Note this selective effect on a greytone image by performing openings by segments of increasing size (images *circuit* and *burner*).

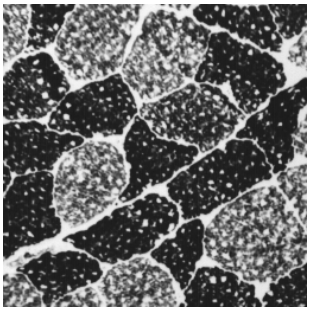
muscle

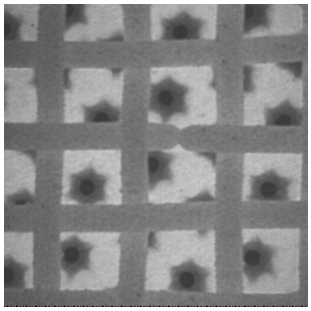
burner

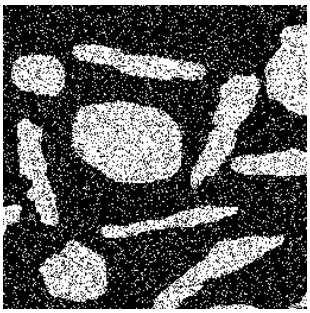
noise

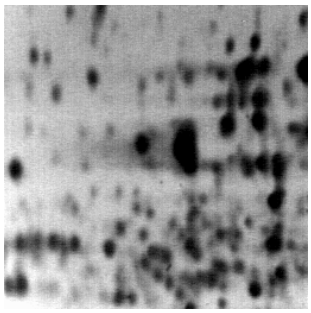
electrop

Exercise n° 3
Opening and closing are good transformations for filtering noise in images. The *noise* image represents a set blurred by a scatter plot and the *electrop* image represents a blurred greytone image.

1) Open the image with an elementary hexagon. Do the same with closing.
2) Perform the two operations successively. Does the order matter?
3) Can you enhance the filtering? (use triangular or 2x2 square openings and closings).

Exercise n° 4 : Generalization of the notion of opening

The notion of opening can be defined in a more general way. An algebraic opening is any transformation that is:
- increasing
- idempotent
- anti-extensive

The notion of closing is defined by duality: increasing, idempotent and extensive.
1) Give some examples of openings and closings.
2) Is the operation consisting in extracting particles with at least one hole an opening? (binary case)
3) To obtain new openings or closings, consider a family (γ_i) of openings or ($\varphi_{i.}$) of closings. Prove that:
$\gamma = \sup_i \gamma_i$ resp. $\gamma = \bigcup_i \gamma_i$ is an opening.
$\varphi = \inf_i \varphi_i$ resp. $\varphi = \bigcap_i \varphi_i$ is a closing.
SupOpen is the MAMBA operator which performs the supremum of openings by segments in the three directions of the grid and **infClose** is the corresponding closing.
4) Observe on the CIRCUIT and TOOLS images that the new openings and closings have a different selective effect compared with those described up to now. We shall see further (chapter 6) how to construct other openings acting still differently.
5) How to compute the area opening of a binary set?

Exercise n° 5

F(λ) denotes the ratio of the opening of size λ of a set X.
1) Verify that:

$$G(\lambda) = \frac{F(0) - F(\lambda)}{F(0)}$$

is always comprised between 0 and 1. Compute it according to the area of the opened set and to the area of the eroded field of measurement D' ($D' = D \ominus 2\lambda H$).
2) Program this measurement. Application to the size distribution of the *metal1* and *metal2* images.

Exercise n° 6: analysis of the distribution of boron fiber

This study illustrates the judicious use of measures for solving a problem of quality control.

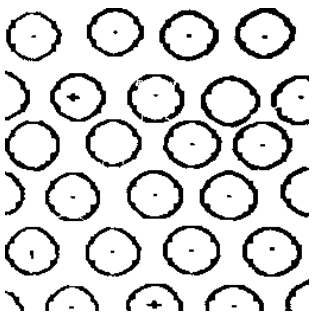
boron1

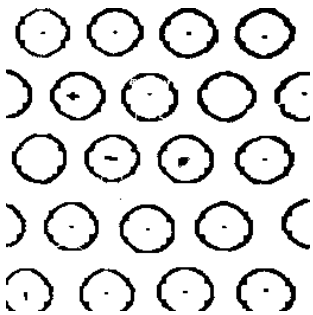
boron2

The *boron1* and *boron2* images represent boron fibers in a composite material. These fibers reinforce the mechanical resistance of the material. The resistance increases in proportion of the regularity of the fibers layout. Therefore, during industrial production, they are as far as possible placed according to a regular hexagonal network. However, irregularities occur.
The problem consists in quantifying these irregularities by means of an appropriate measurement. The image provided is already thresholded.
1) Simplify the images in filling up the fibers (this is not easy at all!). The fibers that cut the field border are also to be filled.
2) Perform hexagonal closings of increasing size and observe the result. Propose an elementary measure to quantify the connections between the fibers?
3) Compute the theoretical value of the specific connectivity number according to the size of the closing, in the case of a regular distribution. Derive a quantifier of the irregularity of the structure.

© 2014, Serge Beucher

Chapter 5

MORPHOLOGICAL FILTERS

5.1. Reminder

Before we can extract any object from a greytone image, it is often necessary to enhance the image. The enhancement of an image is mainly obtained by a filtering operation. A morphological filter is a transformation ϕ which has the two following properties:

(i) ϕ is increasing

(ii) ϕ is idempotent.

5.1.1. Sequential alternate filter

The white (resp. black) alternate sequential filter (ASF) consists, as the name indicates, in alternating morphological openings and closings (resp. closings and openings) of increasing size. Let γ_n be a size distribution and φ_n an anti-size distribution, the white alternate sequential filter of size n of a function f is defined by:

$$\phi_n(f) = \varphi_n\gamma_n\varphi_{n-1}\gamma_{n-1}...\varphi_2\gamma_2\varphi_1\gamma_1(f)$$

Similarly, the black alternating sequential filter of size n of f is defined by:

$$\psi_n(f) = \gamma_n\varphi_n\gamma_{n-1}\varphi_{n-1}...\gamma_2\varphi_2\gamma_1\varphi_1(f)$$

5.1.2. Morphological center

4.1.2.1. Definition

Let (Ψ_i) be a family of increasing transformations. Put:

$$\eta = \wedge\Psi_i \text{ et } \zeta = \vee\Psi_i$$

The center c of the family (Ψ_i) is:

$$c = (I \vee \eta) \wedge \zeta$$

(I represents the identity function).

The center is not a filter (it is not idempotent), but it is convergent when iterated and its limit is a filter.

4.1.2.2. Examples

1. for $(\Psi_i) = (\gamma\varphi, \varphi\gamma)$:

$$c(f) = [f \vee (\gamma\varphi(f) \wedge \varphi\gamma(f))] \wedge (\gamma\varphi(f) \vee \varphi\gamma(f))$$

2. for $(\Psi_i) = (\gamma\varphi\gamma, \varphi\gamma\varphi)$:

$$c(f) = [f \vee (\gamma\varphi\gamma(f) \wedge \varphi\gamma\varphi(f))] \wedge (\gamma\varphi\gamma(f) \vee \varphi\gamma\varphi(f))$$

This center is also called an automedian filter (its limit being a filter).

5.2. Contrasts, Reminder

Let η be an anti-extensive transformation and ξ an extensive transformation of a function f. A three-state contrast of primitives η and ξ is any transformation κ such that, for any f:

(i) $\kappa(f)(x)$ only depends on $\xi(f)(x)$, $\eta(f)(x)$ and $f(x)$ and on possible constants.

(ii) $\kappa(f)(x)$ can only take one of these three values (the choice depending on a decision rule).

Besides, if $\kappa(f)(x)$ cannot take the value $f(x)$, the contrast is said to be a two-state contrast.

EXERCISES

Exercise n° 1

1) Without knowing it, you have already performed a sequential alternate filter (chapter 4, exercise n° 3) on the *noise* image by means of hexagonal and triangular openings and closings.

Continue this exercise:

- by increasing the number of iterations (size of the filter).
- by using different sizes of openings and closings (for example : a size of closing twice that of the opening).

2) Program the sequential alternating filters for greytone images by using the various openings and closings described up to now (hexagonal, dodecagonal, triangular, by sup of linear openings).

Test them on the *retina3*, *burner* and *electrop* images.

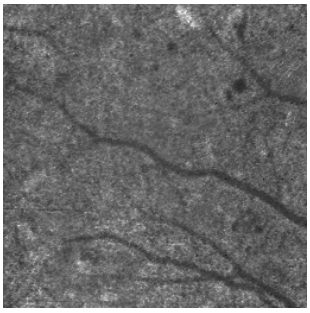

retina3

Exercise n° 2

Let κ be the contrast of primitives ξ and η and its decision rule the following:

if $\xi(f)(x) - f(x) \leq f(x) - \eta(f)(x)$

then $\kappa(f)(x) = \xi(f)(x)$ if not $\xi(f)(x) = \eta(f)(x)$

1) How many states is the contrast κ?

2) Program κ:

a) for η = erosion of size N and ξ = dilation of size N.

b) for η = morphological opening of size N and ξ = morphological closing of size N.

c) for η = opening of size N and ξ = closing of size 5*N.

Apply these transformations to the *chromoso*mes image.

3) Verify that the contrast defined in 2-a is not idempotent and that the one defined in 2-b is idempotent.

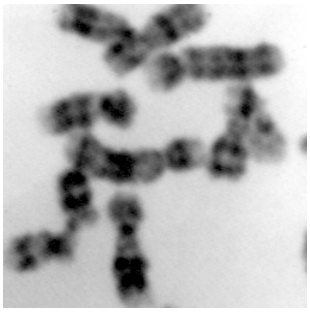

chromosomes

Exercise n° 3

Let κ' be a transformation defined by:

$$\kappa'(f) = 3f - \gamma(f) - \varphi(f)$$

(γ is an opening, φ is a closing).

1) Is κ' a contrast in the sense given above?

2) Program κ' and apply it to the *chromosomes* image.

Exercise n° 4

1) Program the automedian filter (which is not a filter according to the definition given above) and apply it to the *retina3* and *burner* images.

2) How many iterations are required for less than 10 % pixels to be modified? Try with different sizes.

© 2014, Serge Beucher

Chapter 6

GEODESY

6.1. Reminder, binary case

Given a set X, the geodesic distance between two points x and y of X is defined as the length of the shortest path L(x,y) included in X and joining these two points. We can now define balls of size λ in this metric system, and then the erosion and dilation of a set Y included in X by a geodesic ball B .
When one works on digitized sets, it can be shown that the elementary geodesic dilation is defined by:

$$D_X(Y) = (Y \oplus H) \cap X$$

Similarly, the elementary geodesic erosion is defined by:

$$E_X(Y) = X \cap [(Y \cup X^c) \ominus H]$$

H being an elementary digital ball (hexagon or square).

6.2. Greytone case

In the greytone case, the geodesic space under consideration may be either a set X or a function g (the latter case is the immediate generalization of the binary notion applied to sub-graphs). On digitized sets, the following definitions apply:
The geodesic dilation of f into the set X by an elementary hexagon centered in O is defined at any point x by:

$$D_X(f)(x) = \sup_{\substack{b \in H \\ x + \overrightarrow{Ob} \in X}} \left(f\left(x + \overrightarrow{Ob} \right) \right) = \sup\{f(x); x \in H_x \cap X\}$$

Likewise the erosion:

$$E_X(f)(x) = \inf_{\substack{b \in H \\ x + \overrightarrow{Ob} \in X}} \left(f\left(x + \overrightarrow{Ob} \right) \right) = \inf\{f(x); x \in H_x \cap X\}$$

The geodesic dilation of f conditionally to the function g by an elementary hexagon centered in O is defined by:

$$D_g(f) = \inf(f \oplus H, g)$$

Likewise the erosion:

$$E_g(f) = \sup(f \ominus H, g)$$

NB : Note that the duality is different from the one defined in the binary case. Here we simply replace f by m-f (where m=255 for 8 bits images).

© 2014, Serge Beucher

EXERCISES

Exercise n° 1 : Geodesic reconstructions

The **build, dualBuild, hierarBuild, hierarDualBuild** operators, which implement reconstructions of a function f with a function g as marker are already efficiently installed (with different algorithms) in MAMBA.

1) Let X be a set composed of several connected components $\{X_i\}$. A set Y included in X marks one or several connected components of X. Reconstruct the connected components of X marked by Y (these connected components consist of points x of X which are at a finite geodesic distance d(x,Y) from Y).

2) Test this reconstruction on the *tools* image by using as a marker an image entirely set to 0 except in a point (selected preferably at the location of an object) where the value is set to 255.

3) Do the same operation on the *retina1* image, by placing the point on the blood lattice.

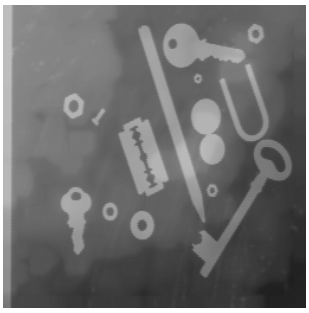

tools

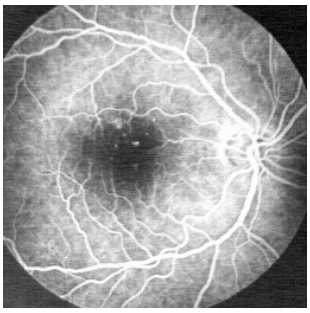

retina1

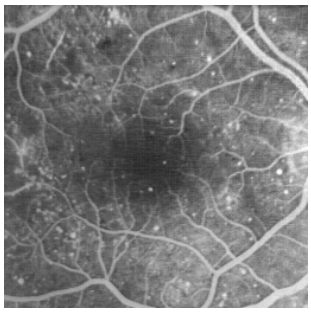

retina2

Exercise n° 2: Opening by erosion - reconstruction

Prove that the reconstruction by geodesic dilation of the erosion of f (resp. X) of size n by the structuring element B conditionally to f (resp. X) is an opening (the center of the structuring element B must be a point of B).

Program these operations, as well as the dual closings and compare them on the *retina1*, *retina2* and *cat* images with the openings previously described.

Exercise n° 3: Individual analysis of particles

1) Design an algorithm allowing the individual analysis of particles, in other words capable of extracting every connected component from an image in order to measure it.

2) Application to the measurement of the area of grains on the *particle1* image.

3) Verify that the transformation $\Psi(X)$ defined in this way:

$$X = \bigcup_{i=1}^{n} X_i \text{ , } X_i \text{ connected component of X}$$

$$\Psi_\lambda(X) = \cup X_j \text{ such that } mes(X_j) > \lambda$$

is a size distribution.

Exercise n° 4: Holes filling, objects cutting edges

1) Apply the geodesic reconstruction algorithm to suppressing the particles cutting the field border. What can be in particular the marking set Y? Application to the *grains2* image.

2) How can you fill the holes in the particles? Design an algorithm and test it on the *holes* and *gruyere* images.

3) On a greytone image, a hole may correspond to what is called a basin if the image is considered as a relief. We can then imagine to fill up these holes, as would rain water, the

exceeding water spilling outside the limits of the image. Similarly to the binary case, design an algorithm for filling the holes on a greytone image and apply it to the *circuit* and *tools* images.
4) Can you find a way to eliminate the inclusions in the *alumine* image?

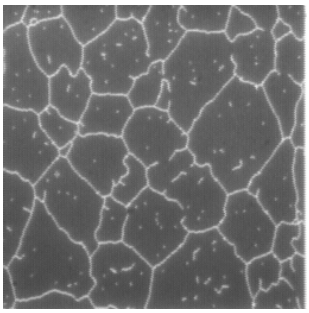

alumine

Exercise n° 5 :Regional maxima and minima
Let p_0 ,...,p_n be the points of the image I. $V(p_i)$ is the value of the image in p_i .

$p_0\ p_1 \ldots p_n$ is called a path if, $\forall i$, p_{i+1} et p_i are neighbors.

$p_0 \ldots p_n$ is said to be strictly ascending if, $\forall i$, $V(p_{i+1}) \geq V(p_i)$ et $V(p_0) < V(p_n)$.

$p_0 \ldots p_n$ is said to be strictly descending if, $V(p_{i+1}) \leq V(p_i)$ et $V(p_0) > V(p_n)$

A connected set X is a regional maximum if there exists no strictly ascending path coming from X:

$$\forall x \in X, \forall (p_i)_{i \in \langle 1 \ldots N \rangle} \in I^N, xp_0 \ldots p_N \text{ is not strictly ascending.}$$

1) Find an algorithm allowing to determine the regional maxima using the successive thresholds of the image and binary reconstruction.
2) In practice, one does not use this method but the following: 1 is subtracted from the image and the resulting image is reconstructed from the initial image. The regional maxima are located where the resulting image differs from the initial image. The dual algorithm generates the regional minima.
Program this transformation. Apply it to the *electrop* image. What do you observe? How can you explain this? Can you propose a solution?
3) The algorithmic method above allows to generalize the notions of minima and regional maxima. The extended regional maxima at a height h are obtained by subtracting the constant h from the initial image. The extended regional maxima are located where the resulting image differs from the initial image. The dual algorithm generates the extended regional minima.
Program this transformation. Apply it for increasing heights to the *electrop* image.

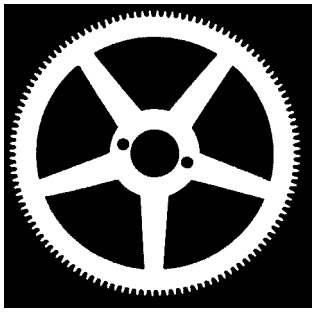

wheel

Exercise n° 6

This exercise shows how a very simple transformation (opening here) combined with geodesic reconstructions can solve a problem of detection and counting of the teeth of a notched wheel when it is associated to a preliminary selection of the zone where these teeth should be. Use image *wheel* to extract and count its teeth.

Exercise n° 7: size distribution of a greytone image

When a size distribution transformation is applied to a binary image, the computed size distribution curve (see chapter 4, exercise 5) may be considered as a texture index characterizing the size of the particles (case of the opening by a disk), the size of the pores separating the particles (closing by a disk) or else the main directions of the image (use of linear structuring elements).

A particularity of the morphological notion of size distribution is that it can be applied to non individualizable structures. The value which is then taken into account is, for example, the subtracted or added area for each operation of increasing size. The size distribution is then said to be "in measure" and is opposed to the size distribution in number which only applies to isolated particles.

The greytone size distribution is also an "in measure" size distribution but here, the measure more often bears on volumes than on areas. The size distribution curve will also be considered as a texture index but this time it characterizes a relief: shape, size, height of the volume structures contained in the sub-graph of the image.

We will try to use a greytone size distribution in order to characterize the presence of nodules (small white domes) on lung radiographs.

Let us recall the properties to be satisfied by a size distribution transformation.

Let X be the initial set (the sub-graph of an image in our case). Let T be the sieving transformation applied to this set. We denote T(X) the part of X which has been retained by the sieve of size 1. If T fulfills the three following rules, it may be considered as a transformation with good size distribution qualities:

1. The operation must be anti-extensive, in other words the part retained by the sieve must be a sub-set of X.
2. The operation must be increasing.
3. The operation must satisfy the following size criterion:

$T_{l1}(T_{l2}(X)) = T_{l2}(T_{l1}(X)) = T_{sup(l1,l2)}(X) \quad \forall\, l1, l2 > 0$

We know that the opening satisfies the three properties.

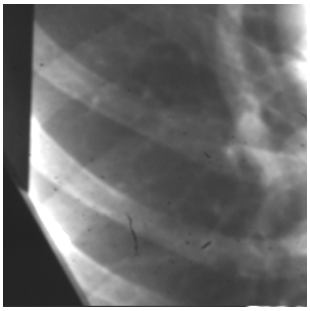

lung1

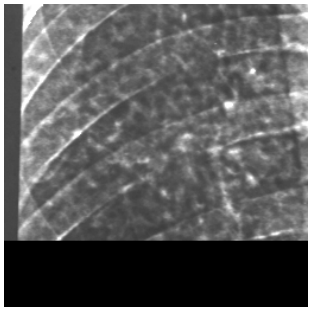

lung2

The images to be studied are *lung1* and *lung2*. *lung1* represents a sound lung, *lung2* a lung with a nodular texture. The nodules are small white "clouds" distributed on the whole image.

1) Which kind of greytone transformation satisfying size distribution rules would allow to reveal the difference in texture between the two lung images?

- Program a size distribution function from this transformation.
- Does it effectively differentiate the two images?
- What do we learn from the position of the maximum of the size distribution curve?
- and from the range of this maximum?

2) What can be the use of a greytone opening by reconstruction? Program the size distribution based on openings by reconstruction and try to explain the differences between the two types of size distribution curves.

3) Indicate the third type of opening that can be used as a basic size distribution function to analyze these images? Why is the range of this curve much lower than the preceding?

4) Is it possible to apply a size distribution in number to a greytone image?

© 2014, Serge Beucher

Chapter 7

RESIDUES I

The following exercises introduce morphological transformations which belong to the class of residual operators. Among them, the gradient and top-hat operators are rather simple (they use simple primitives). Other operators use families of primitives. In this chapter, residues using erosions and openings will be addressed. The next chapter will be devoted to residues based on the Hit-or-Miss Transform (HMT).

7.1. Gradients

7.1.1. Classical gradient

The gradient of a function f defined on $\mathbb{R}^2$ is defined as the vector:

$$\nabla f = \begin{pmatrix} \frac{\partial f}{\partial x} \\ \frac{\partial f}{\partial y} \end{pmatrix}$$

In the digital case, the first-order differences may be used to express the partial derivatives:

$$(\nabla_x f)(x,y) \approx f(x,y) - f(x-1,y)$$
$$(\nabla_y f)(x,y) \approx f(x,y) - f(x,y-1)$$

Digital convolutions of f are recognized by the kernels [-1 1] and $\begin{bmatrix} 1 \\ -1 \end{bmatrix}$.

We could also use the following differences as the expression of the partial derivatives:

$$(\nabla_{2x} f)(x,y) \approx f(x+1,y) - f(x-1,y)$$
$$(\nabla_{2y} f)(x,y) \approx f(x,y+1) - f(x,y-1)$$

They have the advantage of being centered in (x,y). These derivatives are performed with the digital convolutions of f by the kernels [-1 0 1] and $\begin{bmatrix} 1 \\ 0 \\ -1 \end{bmatrix}$.

In practice, other differences are also used, which may be expressed in terms of digital convolutions too. An abundant literature illustrates this subject. For example, the Sobel operator is given for the following convolutions:

$$\frac{1}{4}\begin{bmatrix} -1 & 0 & 1 \\ -2 & 0 & 2 \\ -1 & 0 & 1 \end{bmatrix} \text{ and } \frac{1}{4}\begin{bmatrix} 1 & 2 & 1 \\ 0 & 0 & 0 \\ -1 & 0 & -1 \end{bmatrix}$$

7.1.2. Morphological gradient

The morphological gradient of a function f defined on $\mathbb{R}^2$or on a sub-set is given by:

$$g(f) = \lim_{\lambda \to 0} \frac{(f \oplus \lambda B) - (f \ominus \lambda B)}{2\lambda}$$

where λB denotes a ball of radius λ.

On a hexagonal grid, we get:

$$g(f) = \frac{(f \oplus H) - (f \ominus H)}{2}$$

where H is a hexagon of size 1. This gradient is equal to the gradient module of a function f continuously derivable.

7.2. Top-hat

The top-hat is a transformation that only applies to greytone images. The top-hat WTH of a function f is defined by:

$$WTH(f) = f - \gamma(f) \quad \text{(white Tophat)}$$

Likewise, the conjugated top-hat BTH of a function f is defined by:

$$BTH(f) = \varphi(f) - f \quad \text{(black Tophat)}$$

EXERCISES

Exercise n° 1

1) On the *road* image, apply the morphological gradient of size λ of a function f:

$$g(f) = (f \oplus \lambda B) - (f \ominus \lambda B)$$

where λB denotes a ball of size λ (take here B = H).

2) Program the top-hat WTH(f) associated with the opening by a hexagon of size n and the conjugated top-hat BTH(f).

3) Apply these transformations to the *circuit*, *electrop*, *grains3*, *retina1* and *retina2* images.

4) Note that these operations do not permit the discrimination of the aneurysm vessels (small white spots) on the images *retina1* and retina2 images. Find a top-hat allowing such discrimination.

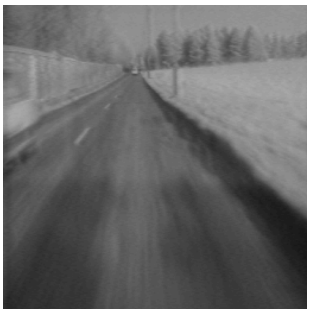

road

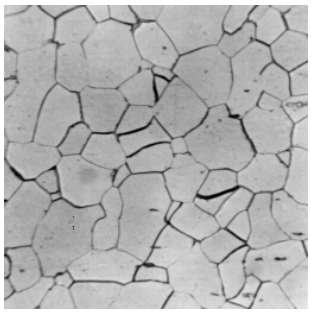

grains3

Exercise n° 2: Ultimate erosion of a (binary) set

Let X be a set. The ultimate erosion of X is defined by:

$$U(X) = \bigcup_n \{x \in X \ominus nH; d_{X \ominus nH}(x, X \ominus (n+1)H) = +\infty\}$$

U(X) is then the set of the connected components resulting from the successive erosions of X that cannot be reconstructed after the erosion of the immediately larger size.

1) Design the algorithm and program the ultimate erosion of a set X.

2) Apply it to the *cells* image. Compute the number of cells in the aggregate.

3) Try to determine the limits of this transformation as a tool for separating particles.

Exercise n° 3: Skeleton by maximal balls (binary case)

Let X be a set. A ball of radius λ included in X is said to be a maximal ball if and only if no ball of a radius strictly larger and containing the ball of radius λ can be found in X.

$$B_\lambda \text{ maximal: } B_\lambda \subset X; \text{ there exists no } B_\mu,\ \mu > \lambda,\ B_\lambda \subset B_\mu \subset X$$

The locus of the centers of the maximal balls of X, S(X) is called the skeleton of X. When X is defined on the hexagonal grid, the notion of maximal ball is replaced by that of maximal hexagon. The purpose of this exercise is to define an algorithm which performs the skeleton S(X) of X.
1) Let $X \ominus nH$, be the erosion of size n of X. Prove that if x is a point of $X \ominus nH$ which does not belong to the open set $(X \ominus nH)_H$, this point is the center of a maximal hexagon of size n.
2) Derive the algorithm performing the skeleton S(X) of X.
3) To any point x of S(X), can be associated the radius r(x) of the maximal hexagon centered in x. The function r(x) of support S(X) is called a quench function. Verify that the pair (S(X),r(x)) suffices to reconstruct the set X:

$$X = \bigcup_{x \in S(X)} H(x, r(x))$$

4) Compare the skeleton of the set X with its ultimate erosion.
5) What are the drawbacks of this transformation in the digital case?

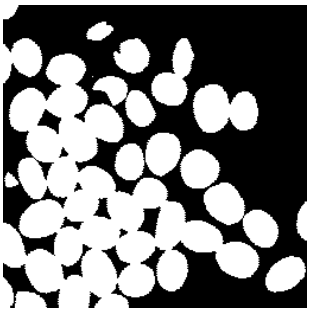

Exercise n° 4: Distance function and maxima
This exercise considers again the notion of distance function introduced in chapter 2 and the corresponding procedure **computeDistance**.
1) Prove that the local maxima of the distance function are the points of the skeleton by maximal balls. Illustrate it on the *coffee* image.
2) Prove that the regional maxima of the distance function are the ultimate eroded sets. Observe it on the *coffee* image. What can be the interest of the extended regional maxima of the distance function? Test it on the *coffee* image.

coffee

© 2014, Serge Beucher

Chapter 8

RESIDUES II
THINNINGS AND THICKENINGS

8.1. Introduction

The transformations developed in the following exercises are more sophisticated. According to our previous comparison, they are the true "machine-tools" of MM. They are at the meeting point of geodesy and homotopy. We have already handled geodesic transformations, therefore we shall only recall the notion of homotopy, and especially that of homotopic transformation.

8.2. Binary thinnings, reminder

Let $T = (T_1, T_2)$ be a two-phase structuring element. The hit-or-miss transformation of a set X by T is equal to:

$$X * T = (X \ominus \check{T}_1) \cap (X^c \ominus \check{T}_2)$$

The thickening of X by T is equal to:

$$X \setminus T = X \cup (X * T)$$

and the thinning is defined by:

$$X \,0\, T = X \setminus (X * T)$$

Thinning and thickening are both dual transformations:

$$(X^c \setminus T)^c = [X^c \cup (X^c * T)]^c = X \cap (X^c * T)^c = X \setminus (X * T') = X \,0\, T'$$

where $T' = (T_2, T_1)$.

8.3. Homotopy

Two paths of a set X are homotopic if it is possible to superpose one another by a sequence of continuous deformations. "Continuous" means without cut and that all intermediary paths are included in X.

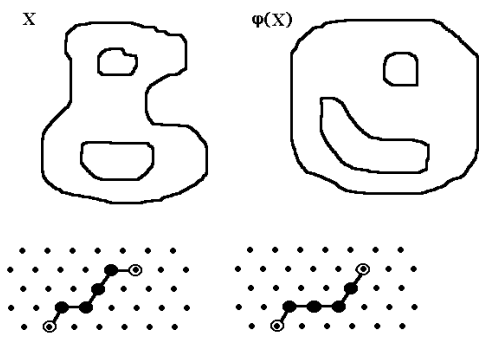

Homotopic paths on the hexagonal grid

By extension, a transformation Ψ which preserves homotopy is said to be homotopic. Intuitively, a homotopic transformation Y = Ψ(X) transforms the set X in a set Y that can be superposed on X by a continuous deformation.
When the set X is digitized according to a (square or hexagonal) grid, matching paths is easy since any path can be defined as the concatenation of elementary edges. A homotopic transformation does not break any paths.

8.4. Greytone thinnings

Let m(x) = $\sup_{y \in T_{2x}} f(y)$ and M(x) = $\inf_{y \in T_{1x}} f(y)$.
The thickening of f by T = (T_1 ,T_2) is defined by :

$$(f \setminus T)(x) = M(x), \text{ iff } m(x) \leq f(x) < M(x)$$
$$(f \setminus T)(x) = f(x), \text{ if not.}$$

The thinning of f by T = (T_1 ,T_2) is defined by:

$$(f \circ T)(x) = m(x), \text{ iff } m(x) < f(x) \leq M(x)$$
$$(f \circ T)(x) = f(x), \text{ if not.}$$

EXERCISES

Exercise n° 1
On the hexagonal grid, the most interesting structuring elements, T = (T_1,T_2) are those defined on the elementary hexagon:

$$T_1 \subset H, T_2 \subset H$$

We can even write: $T_1 \cap T_2 = \emptyset$. Indeed, T_1 and T_2 must have no common point if we want X*T to be different from an empty set.
1) Program the binary and greytone thickening and thinning by any structuring element defined on the elementary hexagon. The hit-or-miss transformation **imhitormiss** is already available.
2) Apply the algorithms to binary images. In particular, perform the following operations:
- delete the white and black isolated points in the *noise* image.
- contour a set in only one transformation.

Exercise n° 2: Geodesic thickenings and thinnings
Let X be a set included in Z. The geodesic thickening of X by a structuring element T included in the elementary hexagon can be defined by:

$$(X \setminus T) = (X \setminus T) \cap Z$$

1) Test this transformation (**geodesicThick**, **fullGeodesicThick**)..
2) Since thinning is the dual operation of thickening, geodesic thinning is defined by:

$$(X \circ T) = Z/[(Z \setminus X) \setminus T']$$

Simplify and program this transformation (**geodesicThin**, **fullGeodesicThin**).

Exercise n° 3
1) Find all possible configurations (up to a rotation) for the neighboring of a point in the hexagonal grid (they are 14).

2) Prove that the relation of homotopy for two paths C_1 and C_2 with same origin and same extremity included in a set X is a relation of equivalence.
3) From this, deduce which of these configurations generate a homotopic thinning.

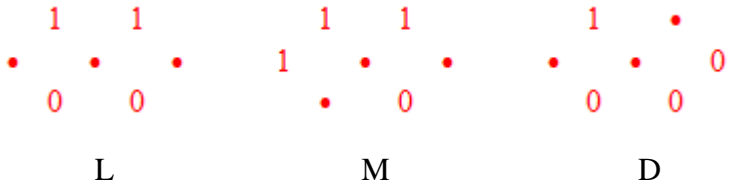

Exercise n° 4
1) Program the connected skeleton by using the structuring elements L, M and D (**thinL**, **thinM**, **thinD**). Compare the results.
2) Indicate the transformations allowing to extract the characteristic points of a skeleton:
- extremities
- n-uple points
- single points

3) The direction of rotation and the starting orientation of the structuring elements used for the different skeletons are totally arbitrary. Consequently, more or less important variations occur in the resulting skeleton. These variations may even generate artifacts.

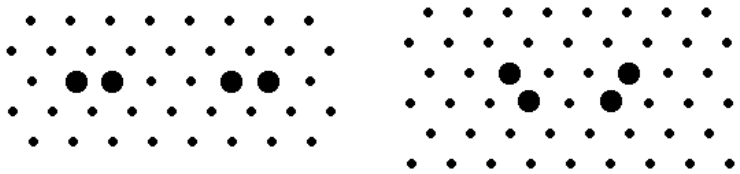

Generate one of the two following images:

Apply to this image a skeleton of type L by thickening, and judge the result. Is it possible to improve the algorithm?

Exercise n° 5
The exercise 3 has allowed you to define homotopic thinnings on an elementary hexagon.
1)

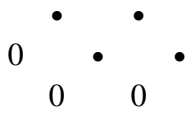

Among the selected configurations, Study their effect on the length of the homotopic paths, after thinning. Indicate in particular why the following configuration is special.

2) Deduce from this an algorithm for detecting the geodesic center of simply connected sets. Program this algorithm.

Exercise n° 6
Program, by means of geodesic transformations, the geodesic skeleton by thickening. Verify in particular that only the M structuring element allows to obtain a correct transformation.

Exercice n° 7

The morphological gradient of a function f of $\mathbb{R}^2$ that takes its values on $\mathbb{R}$ in the direction α is defined by:

$$g^{\alpha}(f) = \lim_{\lambda \to 0} \frac{(f \oplus \lambda L^{\alpha}) - (f \ominus \lambda L^{\alpha})}{2\lambda}$$

where λL^{α} is a segment of length λ in the direction α. In the digital version, the gradient is defined by:

$$g^{\alpha}(f) = (f \oplus L^{\alpha}) - (f \ominus L^{\alpha})$$

where L^{α} is the elementary segment in the direction α of the grid.

In the horizontal plane, the gradient azimuth is the direction of the vector $\overrightarrow{grad}(f)$. It can be defined in the directions of the digitization grid.

A new gradient can be defined in the direction α by means of thickenings and thinnings. The directional gradient in the direction α is defined by:

$$g_{\alpha}(f) = (f \odot T_{\alpha}) - (f \bigcirc T_{\alpha})$$

where T_1 and T_2 form the two-phase structuring element $T_{\alpha} = (T_1, T_2)_{\alpha}$.

The maximal directional gradient may occur in several directions simultaneously. Then, we have to compute the most probable direction. To do so, we take into account that computing these gradients implies that three directions at most can be extracted in the hexagonal grid resp. four in the square grid.

1) Find all possible configurations of maximal directional gradients (up to a rotation, and in the hexagonal grid). Their number is 5.

2) In case of non adjacent directions, the gradient is considered to be 0. In case of adjacent directions, a unique direction is selected, which is the mean direction of all present directions. Which configurations do we obtain (up to a rotation)? Their number is 3. What is the resulting effect and how can it be avoided?

3) Program the directional gradient and apply the azimuth to the *petrole* and *seismic_section* images.

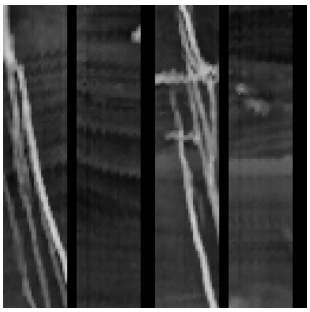

petrole

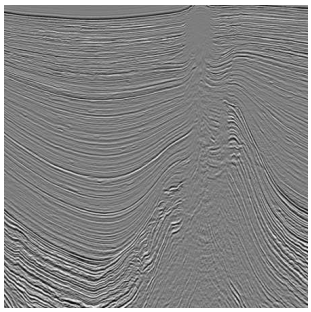

seismic_section

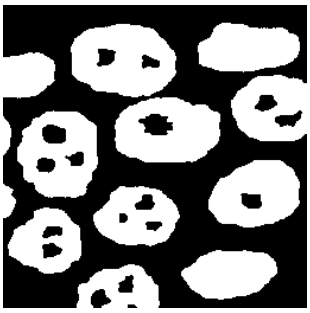

Exercise n° 7: classification of particles

This problem is not related to a particular study but underlies numerous applications. It consists in separating particles or objects according to the number of holes they contain. This kind of problem is particularly found in industrial vision (discrimination of objects according to the number of their perforations), in automated character recognition (character classification), in bio-medical imagery (separation of cells with or without nucleus), etc. This separation is in fact a direct application of the notion of homotopy.

By means of the *gruyere* image, solve the following problems:

1) In the image, separate the particles without hole from the particles with holes.

2) Among the particles with holes, separate those with one and only one hole from those with more than one hole.
3) Among the particles with more than one hole, extract those with two holes only from those with three and more.
4) Is it possible to design algorithms that separate objects according to the number of their holes? Is this separation a size distribution?

gruyere

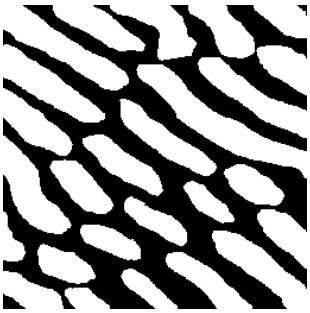

Exercise n°8: dislocations in eutectics
The *eutectic* image represents a lamellar eutectic material. This structure is characterized by a two-phase lamination, with here and there undesirable defects characterized by discontinuous lamellae. These discontinuities due to dislocations in the crystalline assembly of the material jeopardize its mechanical properties. The loss in resistance depends, among other things, on the length of these dislocations. You then have to find a sequence of operations for materializing these dislocations so as to be able to measure their length.
1) Try to detect the extremities of the lamellae (extremities of the skeleton or another solution).
2) Try next to connect judiciously these extremities, so as to obtain an arc materializing each dislocation.

eutectic

© 2014, Serge Beucher

Chapter 9

SEGMENTATION

9.1. Zone of influence

We shall recall briefly what is the influence zone of the connected component of a set.
Let X be a set composed of several connected sub-sets:

$$X = \bigcup_i X_i$$

The influence zone $Z(X_i)$ of the connected component X_i, is the set of the points closer to X_i than to any other connected component of X.

$$x \in Z(X_i) \Leftrightarrow d(x, X_i) < d(x, X_j), \forall j \neq i$$

The points of the space which do not belong to any influence zone are the points of the skeleton by influence zones, or SKIZ.

9.2. Watershed transformation

Let f be a greytone image. f is assumed to take discrete values in the interval $[h_{min}, h_{max}]$.
Denote $T_h(f)$ the threshold of f at level h:

$$T_h(f) = \{p, f(p) \leq h\}$$

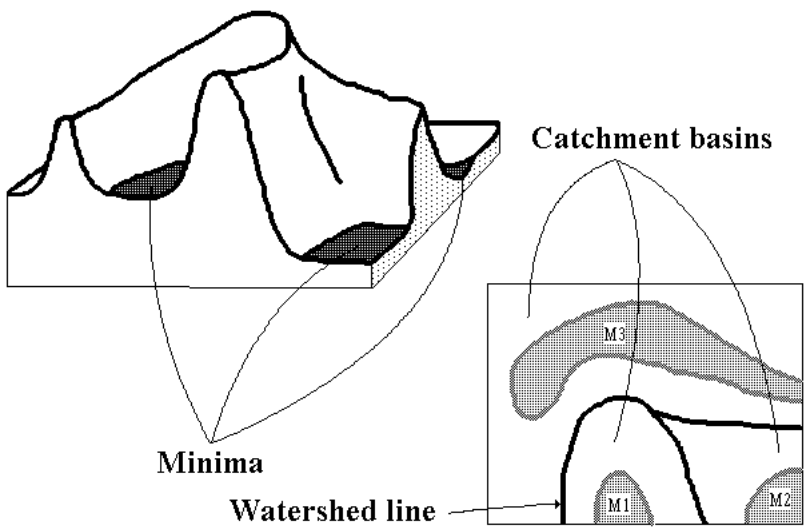

Watershed by flooding

$Min_h(f)$ is the set of the minima of f at level h, and $IZ_A(B)$ represents the influence zone of B in A.
The set of the catchment basins of an image f is equal to the set $X_{h_{\min}}$ resulting from the following recursion:

(i) $X_{h_{\min}} = T_{h_{\min}}(f)$

(ii) $\forall h \in [h_{\min}, h_{\max} - 1],\ X_{h+1} = Min_{h+1} \cup IZ_{T_{h+1}(f)}(X_h)$

The watershed of f corresponds to the complementary set of $X_{h_{\max}}$, i.e. the set of the points which do not belong to any catchment basin.
The recursion described above may be seen as a flooding process. The image f is then considered as a topographic surface in which holes are pierced in every regional minimum. The topographic surface is progressively plunged into water and dams are constructed each time that the waters coming from two distinct regional minima are on the point to merge. At the end of the flooding process the dams correspond to the watershed of f, and they delimit the catchment basins of f.

EXERCISES

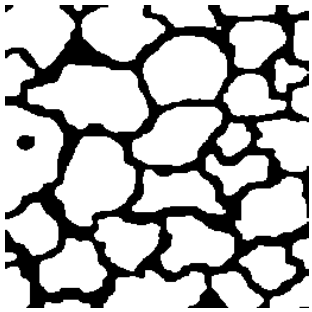

Exercise n° 1 : Skeleton by influence zones
The (binary) *alumine* image represents a polished section of alumine grains. The metallic grains are joined in the material. Since the joint thickness does not exceed a few angstroms, it is then perfectly invisible. In order to reveal it, we proceed to a chemical etching, which considerably enlarges the joints. To study the neighboring relationships between the grains, it is necessary to thin the joints.
1) Perform the SKIZ of the grains (**computeSKIZ**)..
2) Prove that the skeleton by influence zones can be obtained by a watershed with a judicious use of the distance function.
3) Compare on the *coffee* image the result obtained by this method (**fastSKIZ**) with the result obtained with the direct transformation (The SKIZ is equivalent to the watershed of the distance function).

alumine

Exercise n° 2
Program similarly the geodesic skeleton by zones of influence (use **fullGeodesicThick**)..

Exercise n° 3
1) Practice the watershed transforms available in the MAMBA library (**watershedSegment** and **basinSegment**). Apply them to the *electrop* image.
2) An interactive segmentation tool is also available in MAMBA (**interactiveSegment**). Practice it (on *tools* image for instance) and try to show the influence of the position of markers on the segmentation.

Exercise n° 4

The two-dimensional electrophoresis is a technique for separating and identifying proteins. The migration of the proteins on the gel depends on their molecular

weight and on their electric charge. From the *electrop* image we want to extract the contour of each spot of proteins.
1) Detect the regional minima of the image. What is your conclusion? Which transformations can we apply to the image? Detect the new minima. From now on, we shall work on this image.
2) Define the morphological gradient of size 1. Detect the gradient minima. Perform the watershed transform. Is the result satisfactory?
3) We will try to obtain a better result. To do so, we will first seek to detect the markers located inside the spots and to contour the exterior markers as well.
- What can we take as interior markers?
- As exterior markers?
- Perform the watershed transform controlled by this new set of markers.

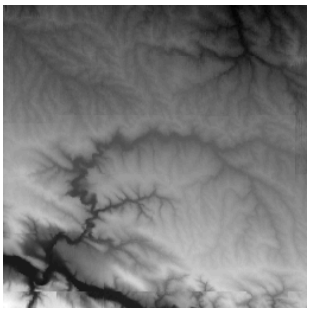

Exercise n° 5: catchment basins in a digital elevation model
This study uses the segmentation of images by watershed. It is devoted to the extraction of the catchment basins of a digital elevation model.
The *relief* image represents a digital elevation model (DEM). In this model, the altitudes of the topographic surface are sampled at the nodes of the square grid. The purpose of this study is to define an algorithm for extracting the catchment basins from the topography. This may appear to be easy since such a transformation already exists in your toolbox. However you will see that this application is more difficult than it seems because of the noise present in the image.
1) Extract the regional minima from the *relief* image.
2) Segment the *relief* image into its different catchment basins and verify that to each regional minimum corresponds one and only one catchment basin.
The presence of undesirable regional minima within the digital elevation model induces an over-segmentation. In fact, assuming that there is no closed depression, any regional minimum should correspond to an outlet and should appear on the field border of the image.
3) Indicate a procedure to suppress regional minima located inside the model. Display the mask of the pixels modified by this procedure. What are the properties of this transformation?
4) Apply the watershed transformation to the modified *relief*.
5) Propose and test a method for obtaining the catchment basin related to any point of the model.
6) What strategy would you adopt if there really existed closed depressions on the topographic surface (such as volcanic craters)?

relief

Exercise n°6: separation of particles (first approach)
You have already defined the ultimate erosion of the *cells* image. Using the same image, try to design an algorithm to segment the cells by means of binary operations only.

1) Use the geodesic skeleton, or even better, the geodesic SKIZ of the ultimate eroded sets in the initial set. Is the segmentation satisfactory?
2) How can you improve this segmentation? (by taking into account the order of the ultimate eroded sets). Use again the watershed transform and use it on the complementary of the distance function $f(x) = d(x,X^c)$ (**computeDistance**).

Exercise n° 7: separation of particles (second example)
The previous case-study showed how to program watershed segmentation by means of binary operations only. It also presented an ideal case of segmentation which works immediately. This is not always the case as will prove the next example.
1) Apply the segmentation algorithm seen previously on the *coffee* image. What can you observe? Why?
2) Show how the filtering of the distance function allows to overcome this difficulty.

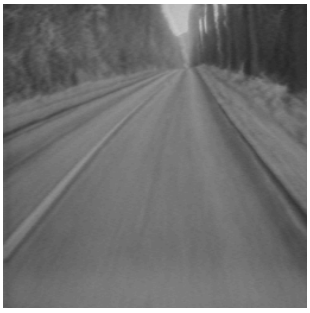

Exercise n° 8: road segmentation
The purpose of this exercise is to extract the roadway in the *route* image. This corresponds to the first step of the road segmentation procedure used to initiate the process on a sequence of images (see the MAMBA examples).
1) Use the hierarchical segmentation operators (**enhancedWaterfalls**, **segmentByP**) to define a road marker. Generate an outside marker from the first marker.
2) Use the marker-controlled watershed transform (**markerControlledWatershed**) to segment the road.

route

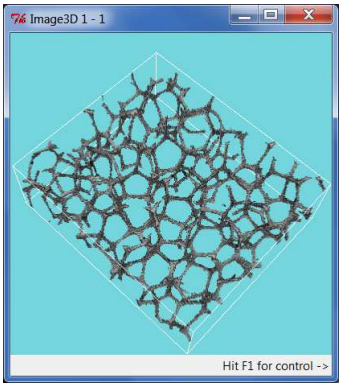

Exercise n° 9: pellets segmentation in a 3D polyurethane foam
This 3D segmentation example shows that a process which has been designed for 2D images can be applied directly to 3D images thanks to the availability in mamba3D module of operators which are the simple transposition of 2D operators.
The initial 3D *foam* image represents a foam made of polyurethane pellets. However, these pellets are so compressed that the separation walls between them have disappeared. Only corners at the junction of adjacent pellets are still visible. Nevertheless, it is possible to rebuild the separation walls with a procedure which is, in 3D, similar, indeed identical, to the approach used to segment coffee grains in exampleA2.py (coffee grains separation and counting).
1) Use the display operators in mamba3D to display yhe initial image.
2) Transpose in 3D the segmentation process defined for the coffee grains by using the corresponding 3D operators available in the 3D module.

foam

Exercise 10:

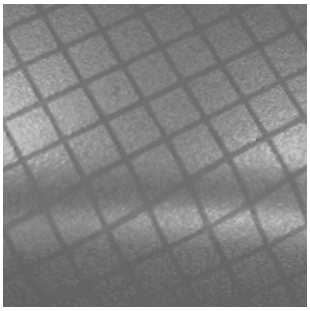

stamped grid on steel

A regular grid has been printed on a steel sheet before its stamping. This example shows how the crossing points of this grid after stamping can be extracted. The new position of each point indicates its displacement during stamping and therefore the degree of stress exerted locally on the steel sheet.

1) Design a filtering procedure applied on the *steel_sheet* image to extract sufficiently good markers of the grid cells (we suggest to use levellings filters. Don't try to attain perfection, multiple markers in a single cell are allowed).

2) Use the watershed operator to extract the grid.

3) Extact the crossing points of the grid.

steel_sheet

Exercise n° 11: analysis of a burner

The *burner* image represents a detail of a gas heating appliance. The infrared emitter consists of:

- a ceramic plaque with cylindric holes opening onto the surface by cavities forming truncated cones with a hexagonal base.
- a raster formed of longitudinal and transversal metallic wires.

From a morphological point of view, the interesting structures are the following:

- The raster which appears on the image under the form of linear horizontal and vertical structures in light grey tone.
- The hexagonal structures a little darker.
- The black spots situated inside the hexagons. Both spots and hexagons may be partially hidden by the raster.
- The background of the image present higher grey levels (white tone).

The purpose of this study is to extract a mask of the raster and to be able to place correctly (with respect to the grid) the center of the spots.

1) What kind of grid is it interesting to use?

2) Use morphological filters in order to reduce the granular aspect of the image without modifying the structures of interest. Do you note a significant difference between the filters based on closing-opening and those based on opening-closing?
3) Segment the raster by using only greytone transformations. Do we obtain an equivalent result with binary operations? How can we solve this problem on a hexagonal grid?
4) Try to isolate the black spots by a morphological top-hat. Is the result satisfactory? How can you explain that the spots close to the raster seem to be more contrasted than the others when a top-hat of size 7 is used? How can you explain that a top-hat of size 14 produces the opposite?
5) Find a transformation that detects the "valleys" on a depth criterion without taking the size criterion into account?
6) Detect the centers of the black spots. Is there a way of detecting the spots whose centers are hidden by the raster?